Section 4.5 – Graphs of Sine & Cosine Functions (Day 3)

Sketch graphs of the following. Graph at least two periods!

a)

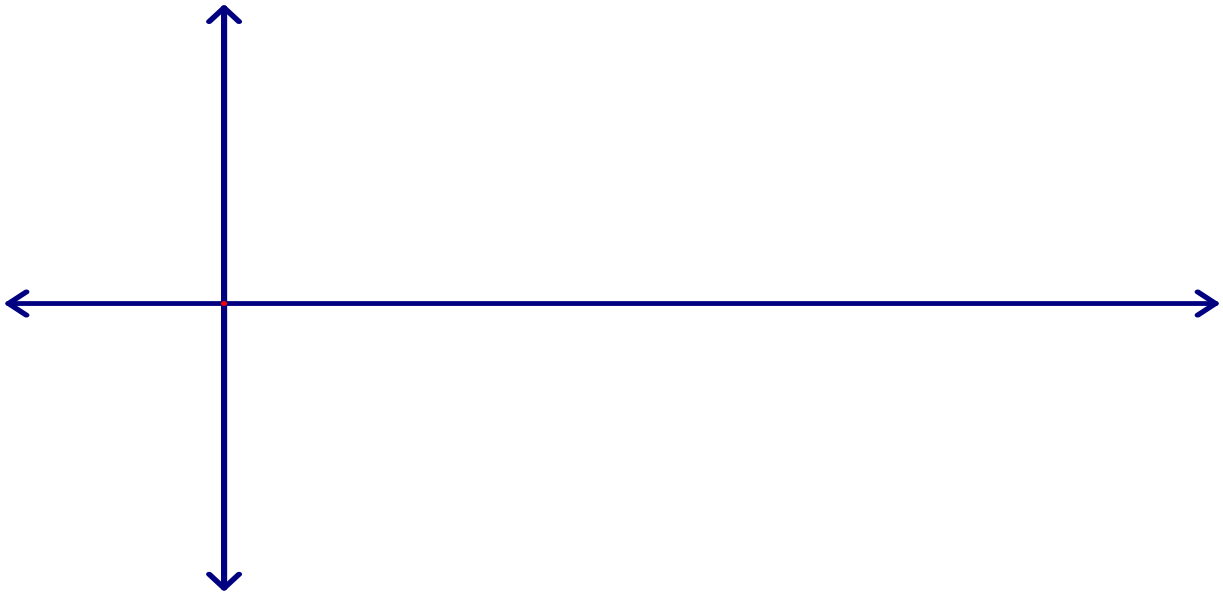

$y = \frac{1}{2}\sin\left(x - \frac{\pi}{3}\right)$

b)

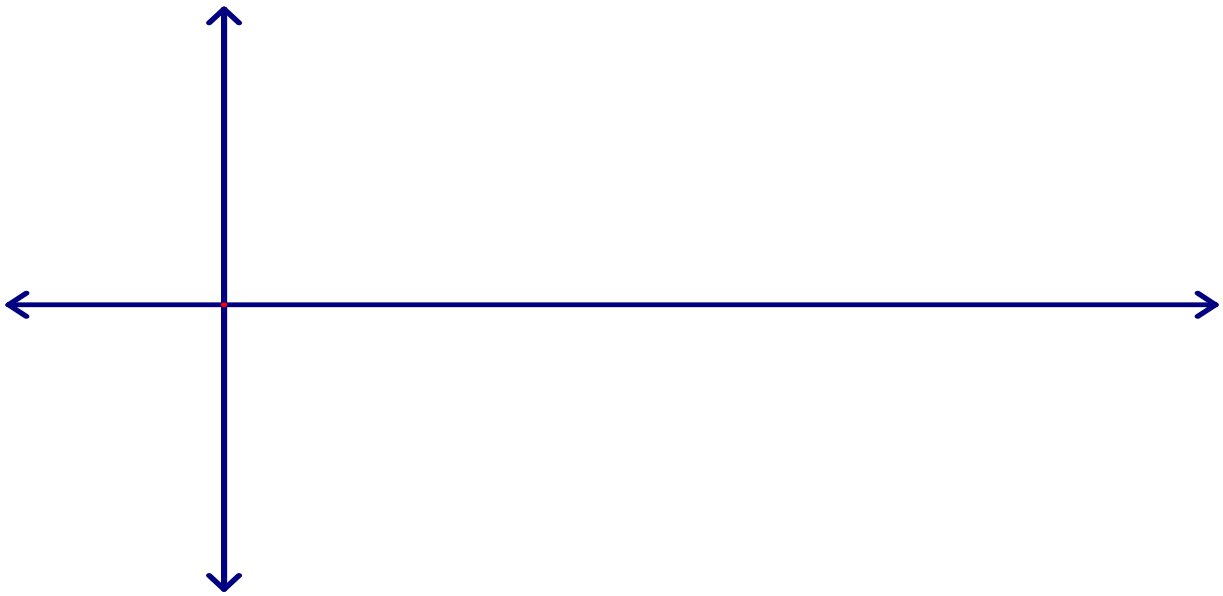

$y = -3\cos(2\pi x)$

Section 4.5 – Graphs of Sine & Cosine Functions (Day 3)

c)

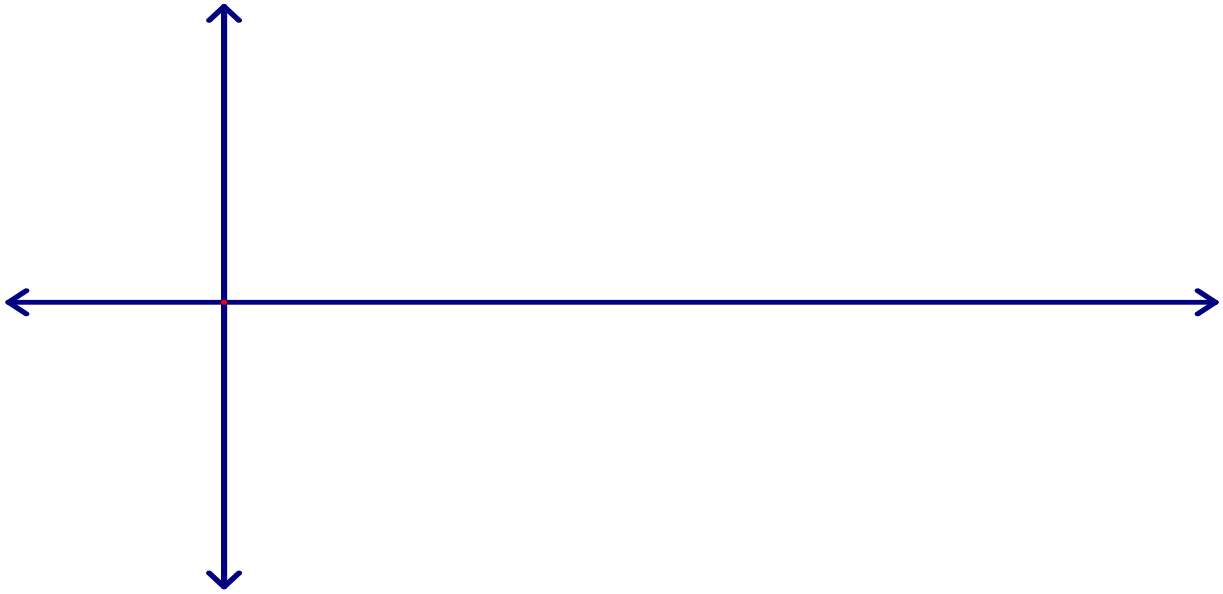

$y = 4\cos 3x + 2$

d)

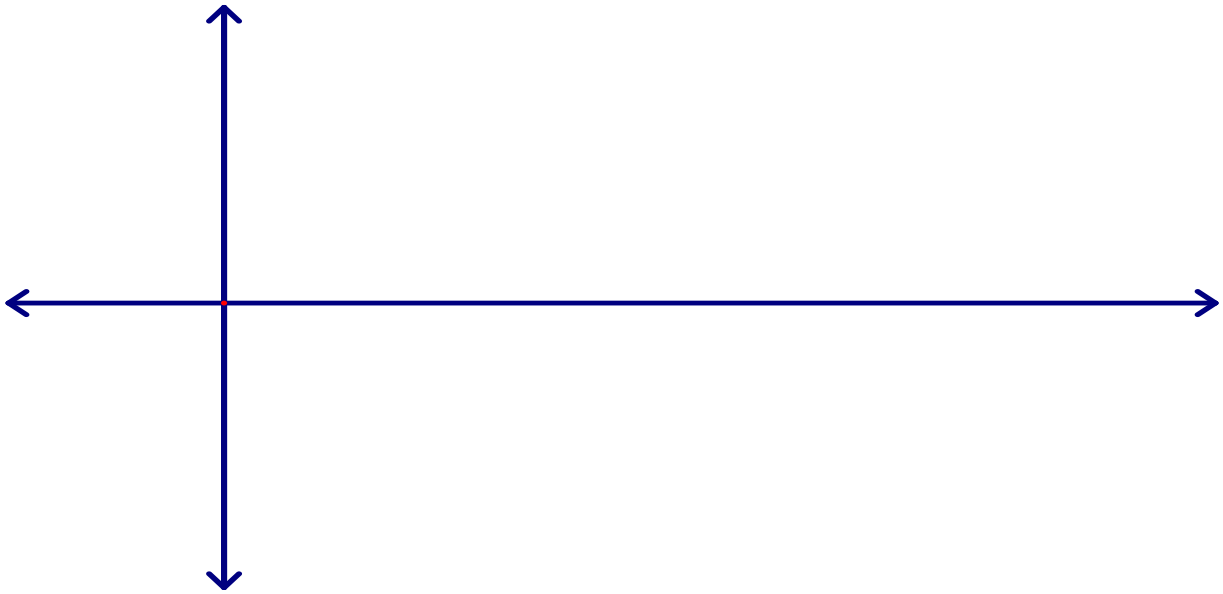

$y = -\sin 2(x - \pi) - 1$